Cambridge O Level

Cambridge International Examinations
Cambridge Ordinary Level

GEOGRAPHY **2217/12**

Paper 1 **October/November 2014**

INSERT

1 hour 45 minutes

6772417024-I

READ THESE INSTRUCTIONS FIRST

This Insert contains Photographs A, B, C and D for Question 2, Photographs E and F for Question 3, and Photograph G for Question 4.

The Insert is **not** required by the Examiner.

This document consists of **8** printed pages.

DC (ST/SW) 108700
© UCLES 2014

CAMBRIDGE International Examinations

[Turn over

https://xtremepape.rs/

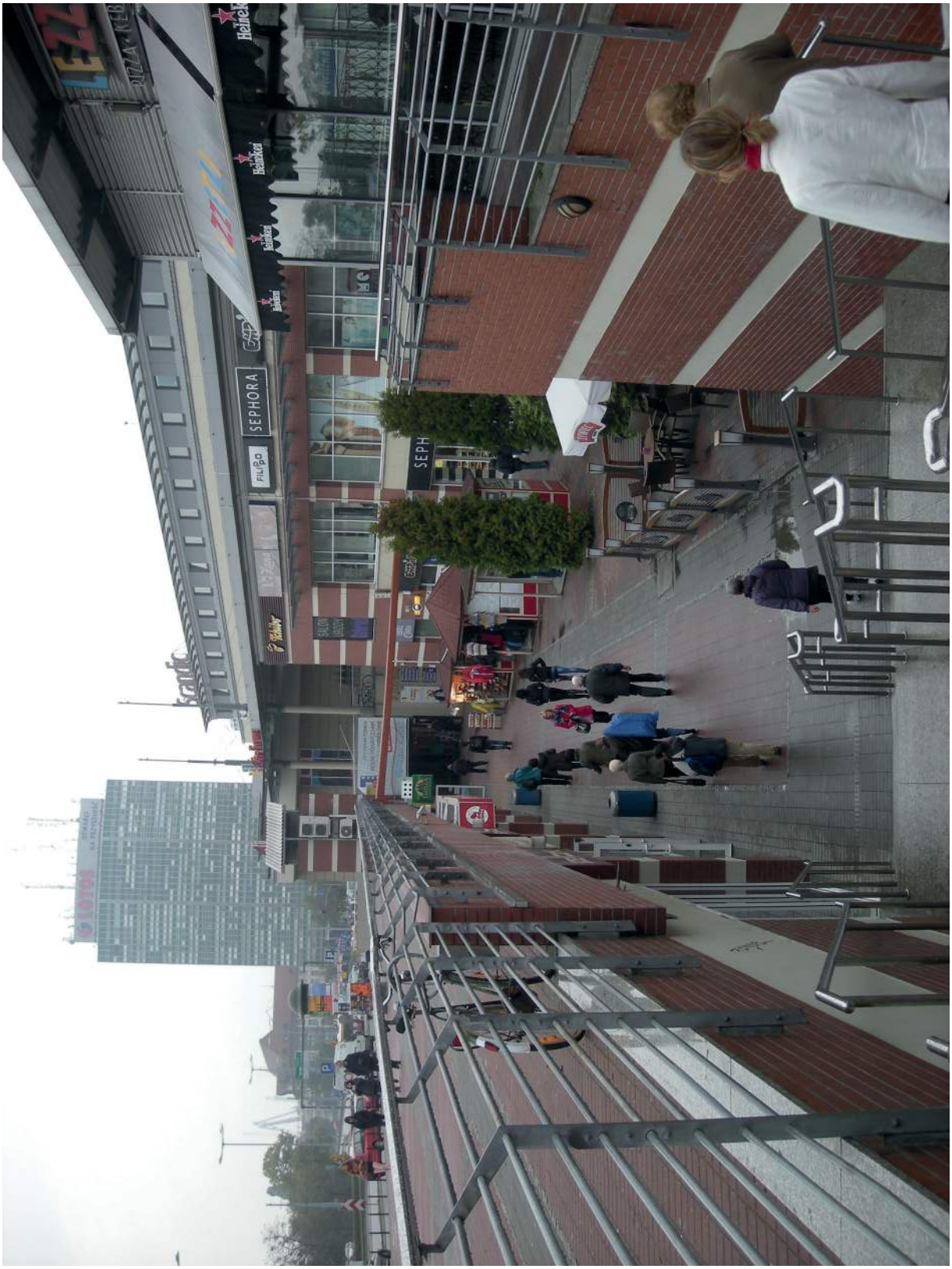

Photograph A for Question 2

https://xtremepape.rs/

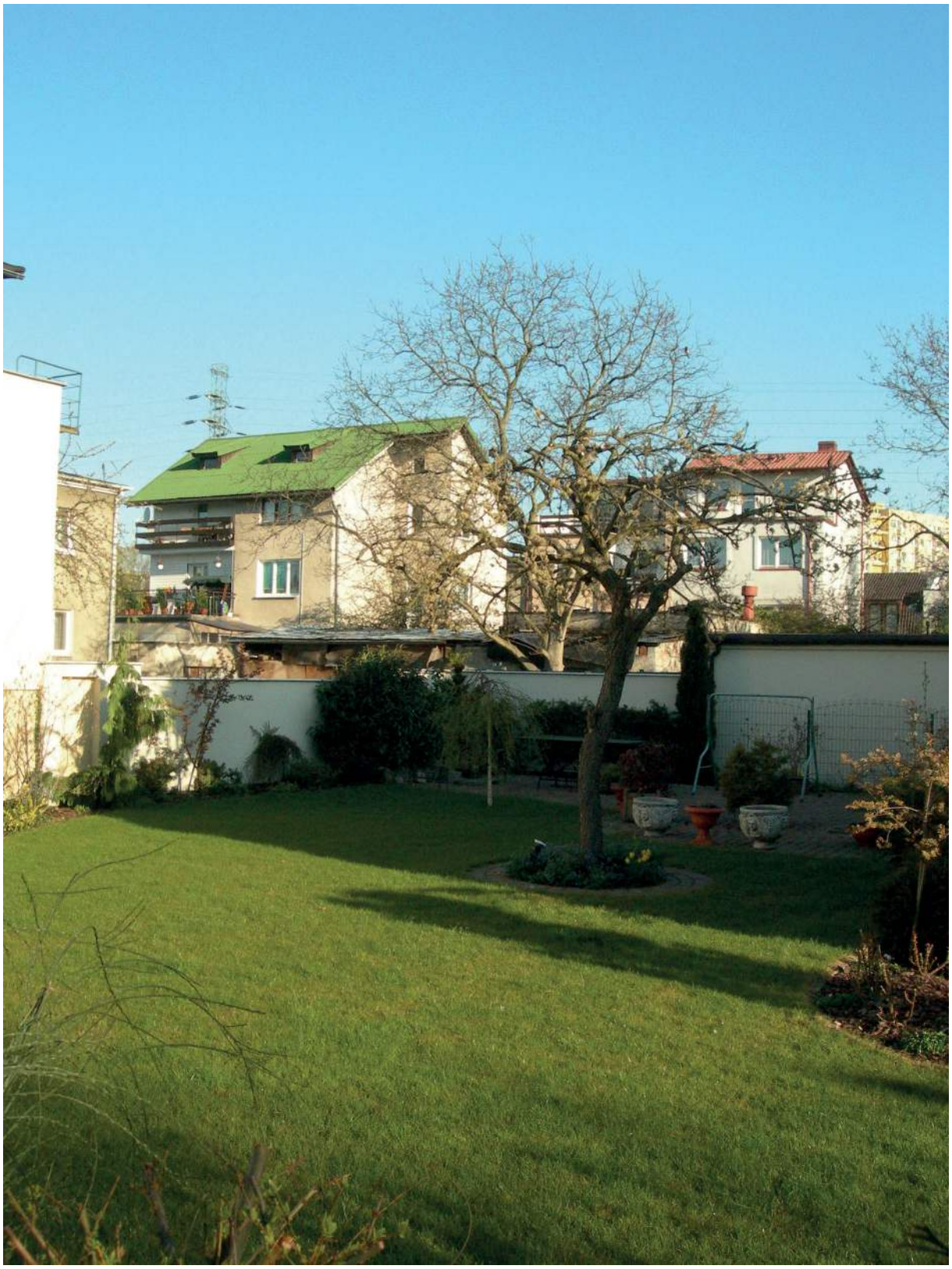

Photograph B for Question 2

© UCLES 2014

https://xtremepape.rs/

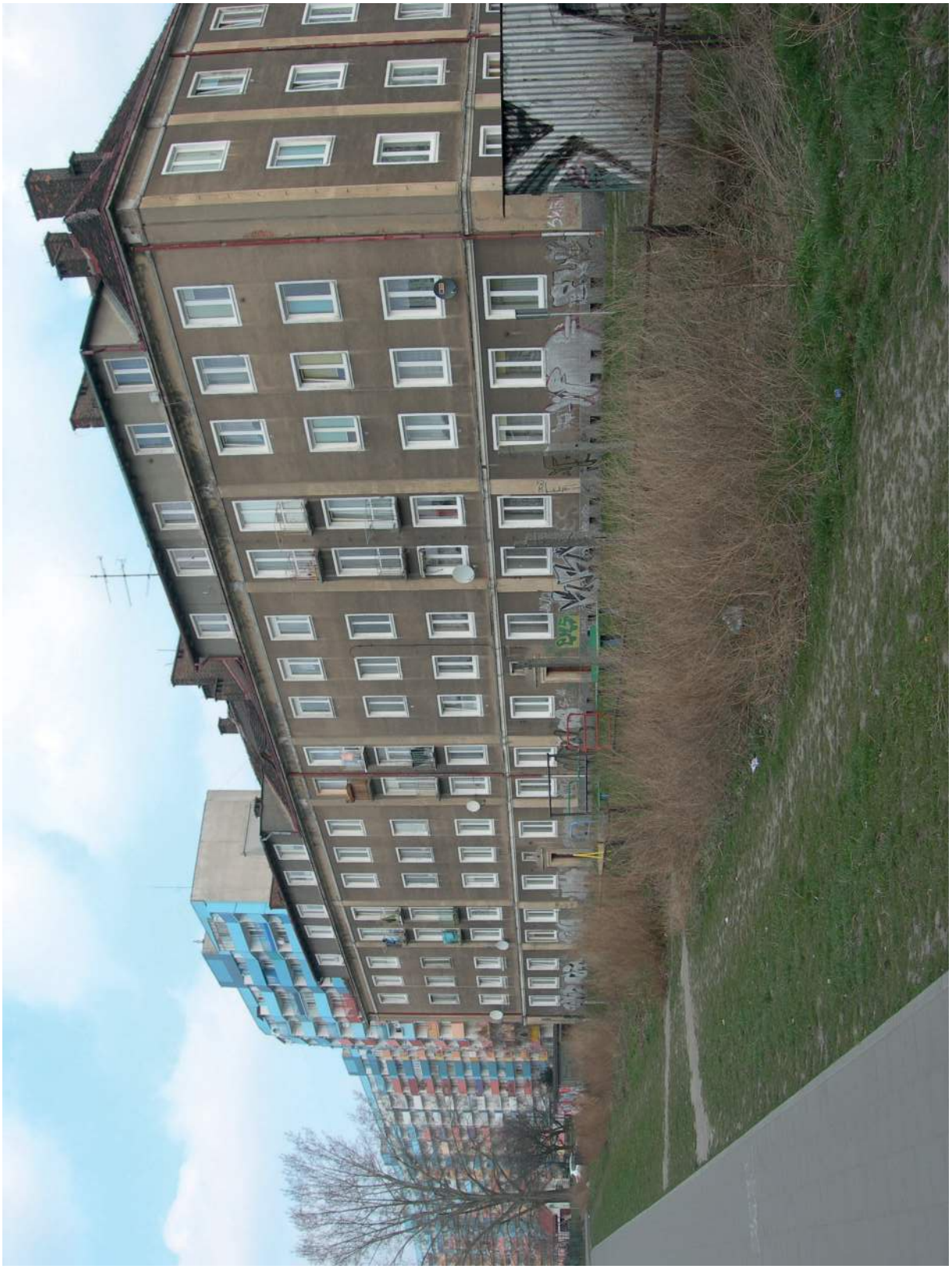

Photograph C for Question 2

https://xtremepape.rs/

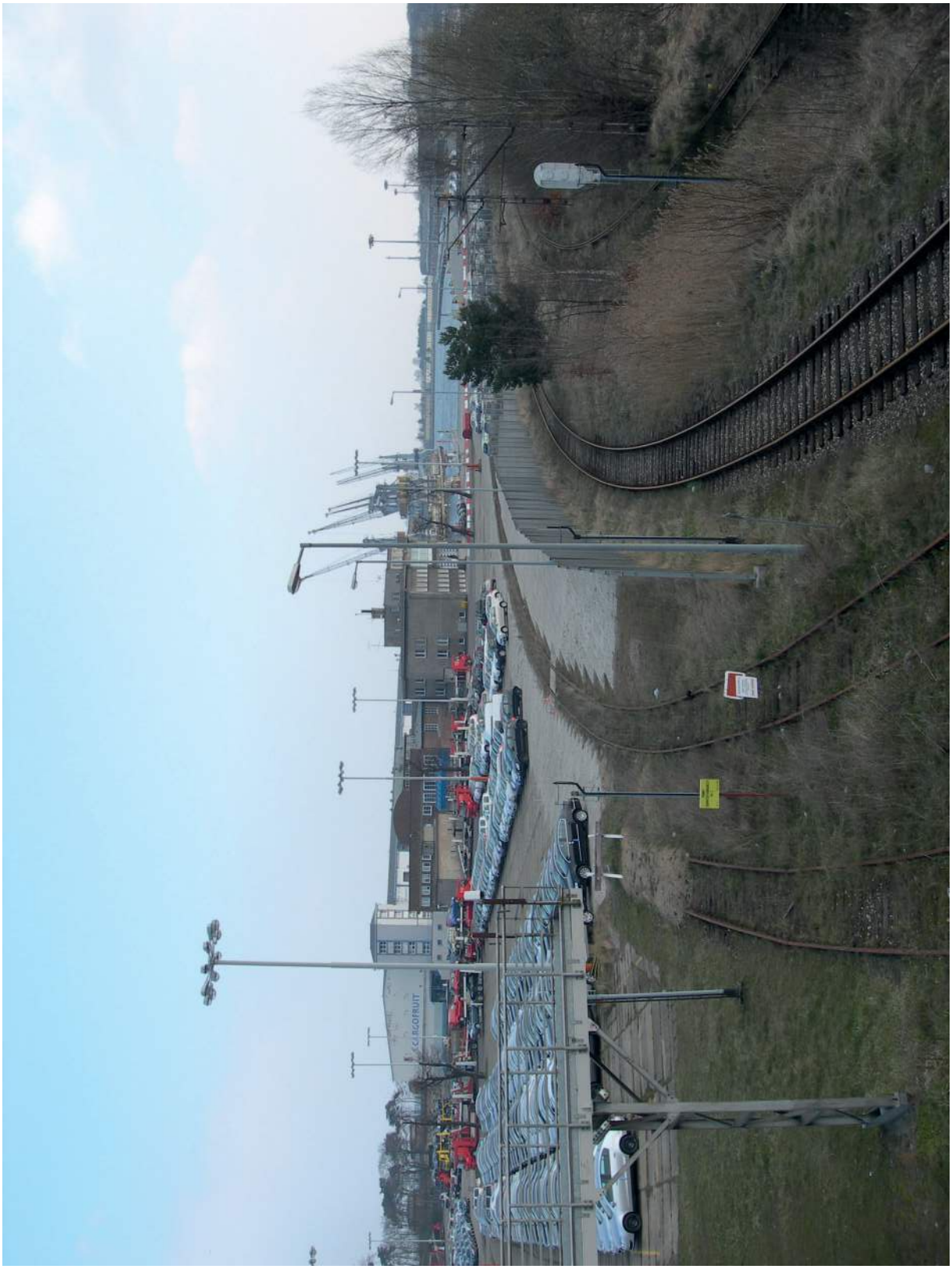

Photograph D for Question 2

https://xtremepape.rs/

Photograph E for Question 3

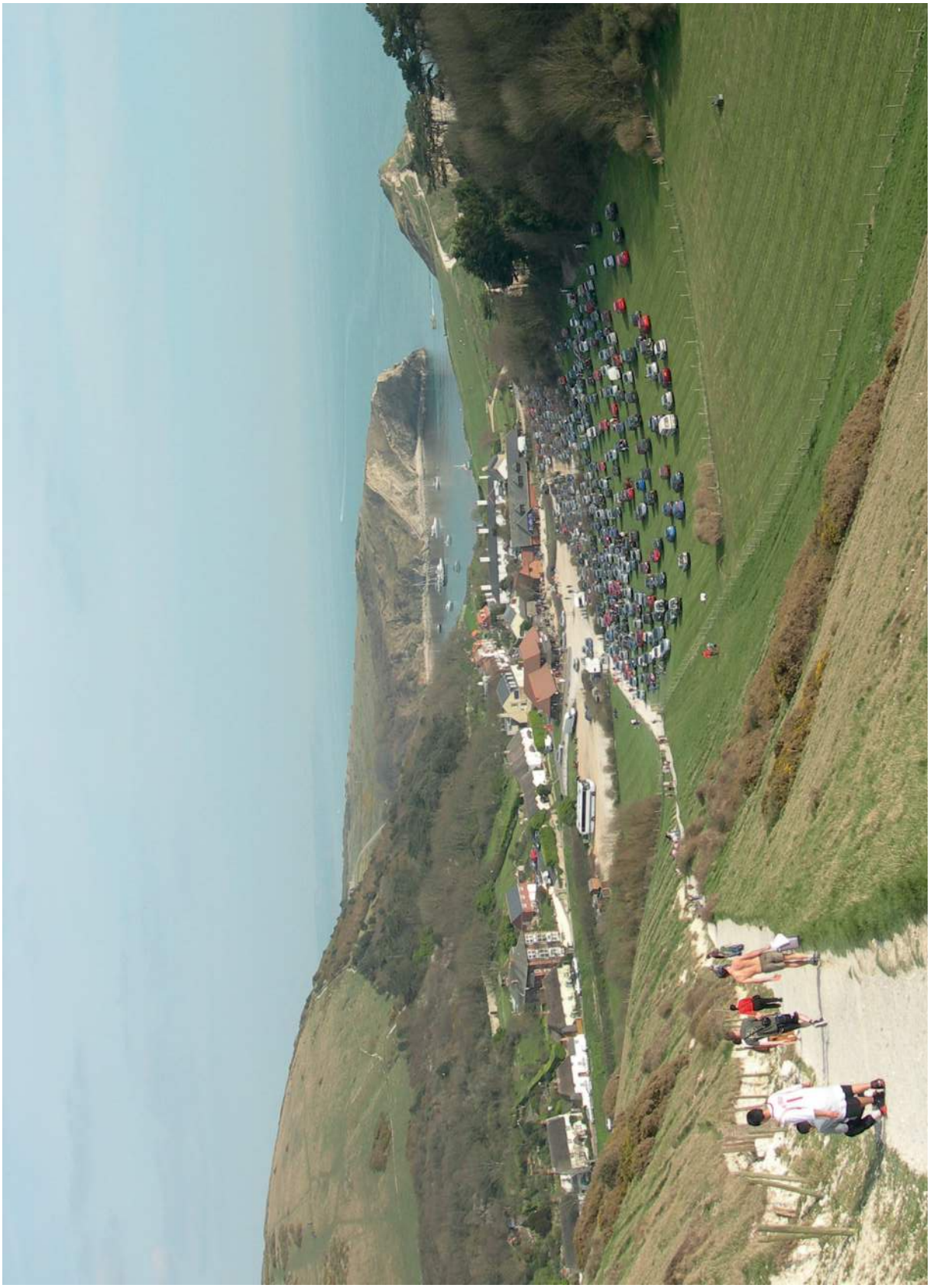

https://xtremepape.rs/

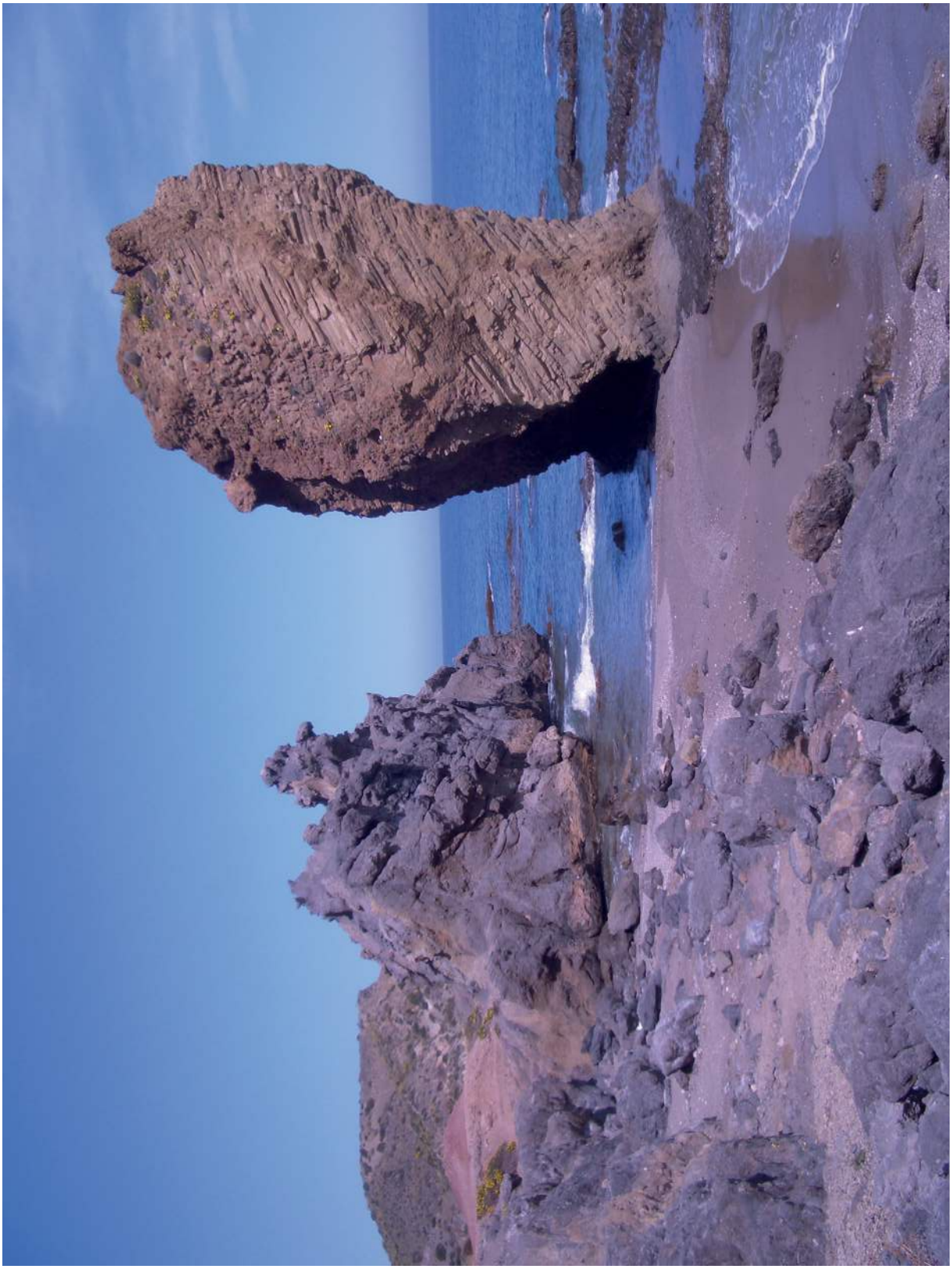

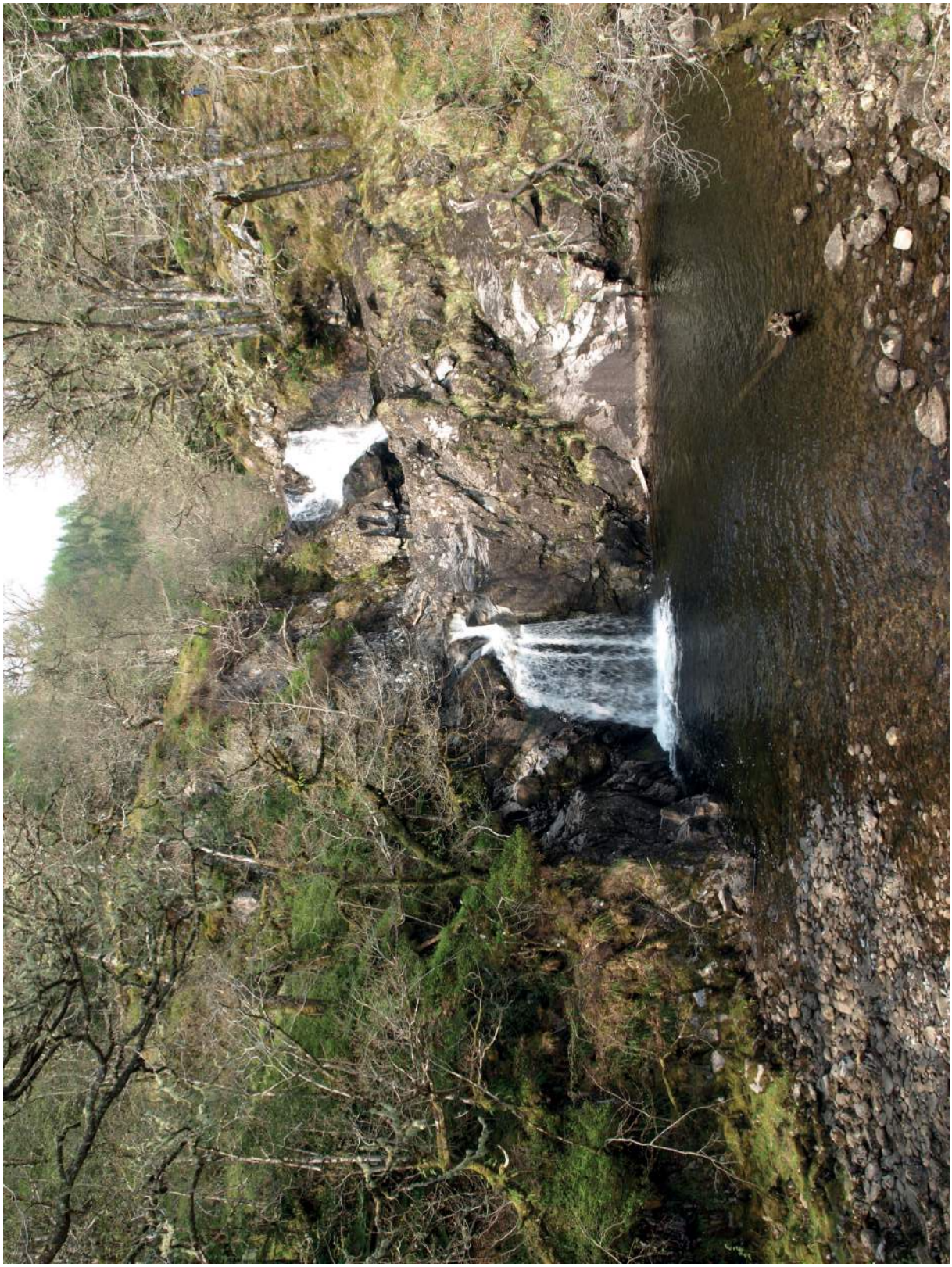

Photograph F for Question 3

https://xtremepape.rs/

Photograph G for Question 4

Copyright Acknowledgements:

Question 2 Fig. 4	© Michael Raw; *Geography in Place: Homework Copymasters*; Collins Educational; 1999; ISBN 0003267032.
Question 2 Photographs A–D	S. Sibley © UCLES.
Question 3 Photographs E & F	S. Sibley © UCLES.
Question 4 Photograph G	S. Sibley © UCLES.

Permission to reproduce items where third-party owned material protected by copyright is included has been sought and cleared where possible. Every reasonable effort has been made by the publisher (UCLES) to trace copyright holders, but if any items requiring clearance have unwittingly been included, the publisher will be pleased to make amends at the earliest possible opportunity.

Cambridge International Examinations is part of the Cambridge Assessment Group. Cambridge Assessment is the brand name of University of Cambridge Local Examinations Syndicate (UCLES), which is itself a department of the University of Cambridge.

© UCLES 2014

https://xtremepape.rs/